PhyzJob: Graphing Little Dudes I

POSITION VS. CLOCK READING IN UNIFORM MOTION

Suppose something is moving. If you collect corresponding clock reading and position measurements, these numbers form ordered pairs that can easily be graphed. Consider the various little dudes shown below. They exist and move along a sidewalk marked in 1 meter increments. We are given snapshots of them at regular time intervals. Follow the instructions given below to construct and analyze position vs. clock reading graphs.

1.

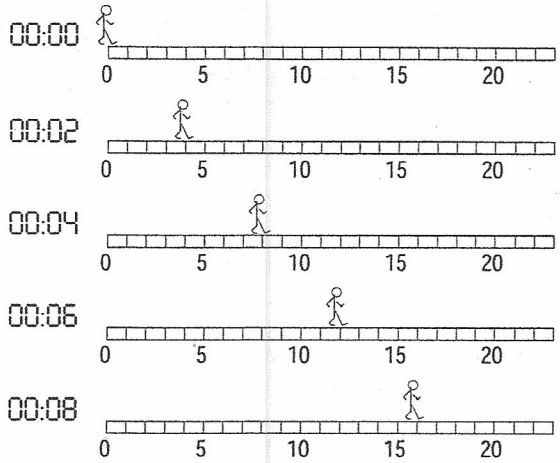

Complete the data table to the right based on the diagrams of Walking Dude below.

Clock Reading t (s)	Position x (m)

2. Write the equation for finding speed (v) when given a **distance** (difference between two positions x_1 and x_2) and the corresponding **interval** (difference between two clock readings t_1 and t_2). After writing the equation, apply it to find the speed of Walking Dude.

3.

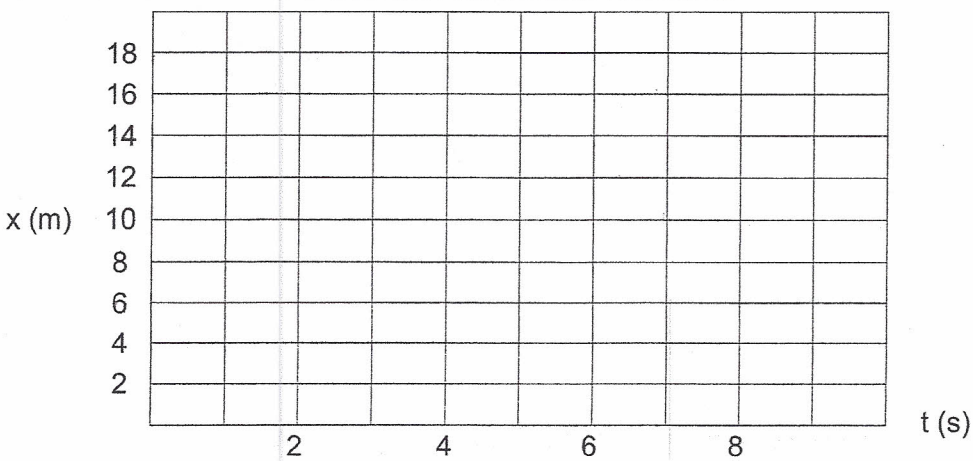

Plot the points from the data table on the graph provided below.

POSITION vs. CLOCK READING

4. What assumptions about Walking Dude would we have to make if we wanted to connect the dots on the graph to form a straight, continuous line?

The Book of Phyz © Dean Baird. All rights reserved.

5. Make those assumptions and draw the line of the graph. Label the line, "Walking Dude."

6. What does the notation Δt mean and what is Δt between 5s and 8s?

7. What does the notation Δx mean and what is Δx **on the graph** between 5s and 8s?

8. What relation can you use to find the slope of the graph, in terms of *rise* and *run*?

9. What quantity represents *rise* on our graph? What represents *run*?

10. What *equation* would you use to determine the slope of a position vs. clock reading graph? (Do not use any numbers yet, simply state the equation.) Does this equation look familiar? If not, it is wrong; if so, where have you seen it before?

11. Apply the equation and determine the slope of Walking Dude's position vs. clock reading graph.

12.

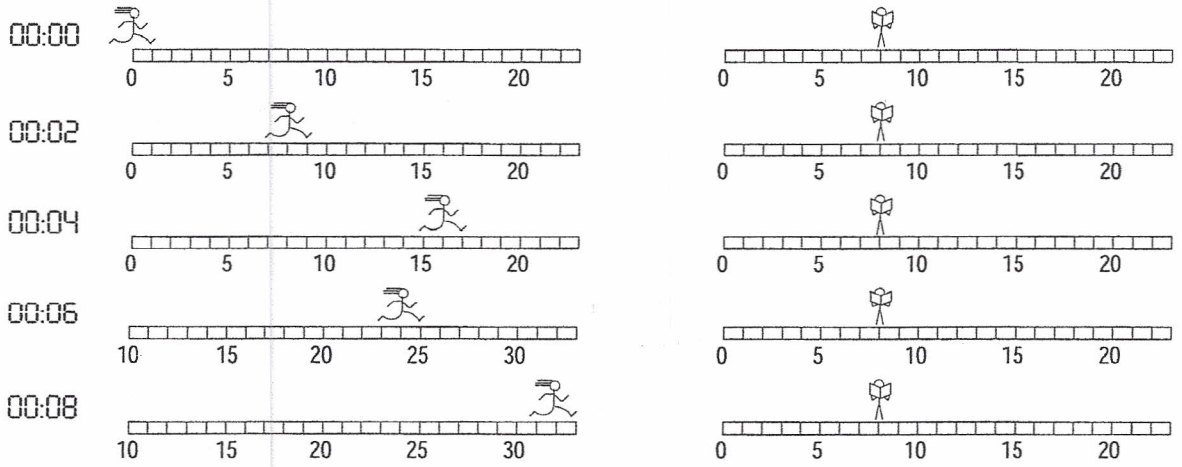

On the axes on the front, plot position vs. clock reading for the two other little dudes shown below. (Running Dudette starts at 0m at 0s; Reading Dude starts at 8m at 0s.) Don't forget to label the plots!

13. What would a line with a shallower slope than that of Walking Dude mean?

14. What would a line with a negative slope mean?

15. What would a vertical line on the position vs. clock reading graph mean?

16. Draw a line parallel to the position vs. clock reading graph of Walking Dude, but starting at (0s, 8m). It's the graph for Walking Dude II. What was different about Walking Dude II?

The Book of Phyz © Dean Baird. All rights reserved.